Writing a Numeral to Represent Members of a Set (Numbers 1-10)

					(5)
					(10)
					(15)
					(20)